Multiplication

Name : ..... Class : .....

Write the expression for the following illustrations

1.	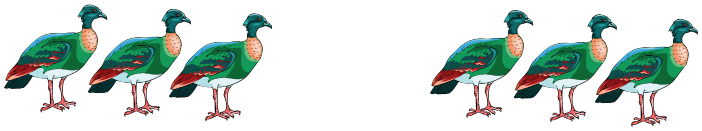	3 x 2 = 6
2.	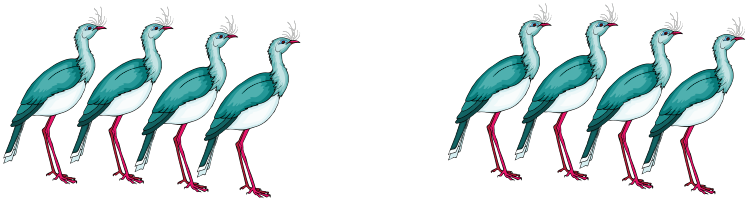	
3.	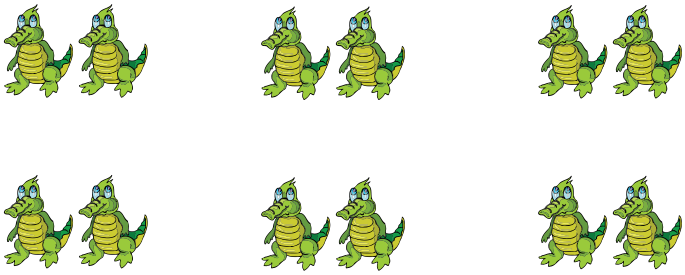	
4.	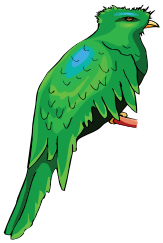	
5.	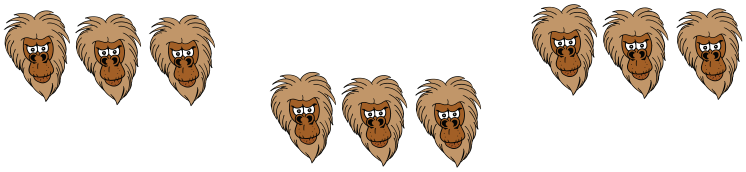	
6.	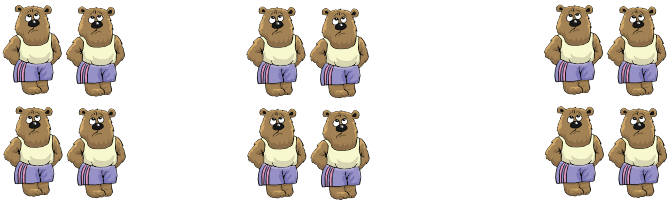	